Loop Lengths

For each grid, draw a single continuous loop connecting neighbouring dots horizontally or vertically. All letters inside the loop must spell out the length of the loop when ordered correctly.

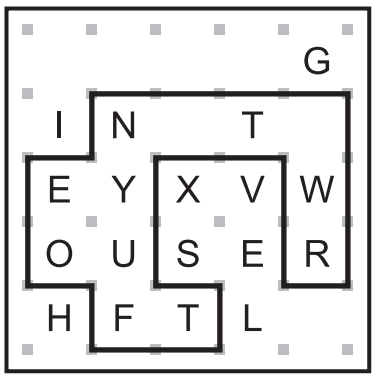

Example:

1

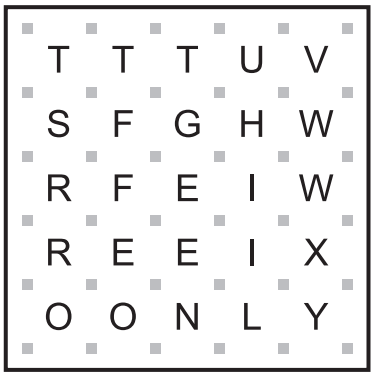

2

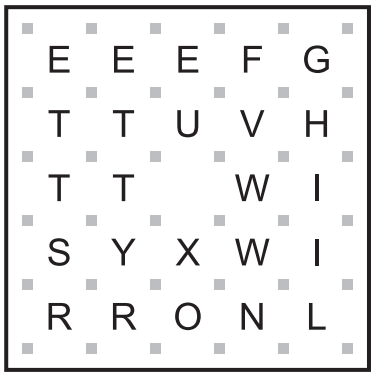

3

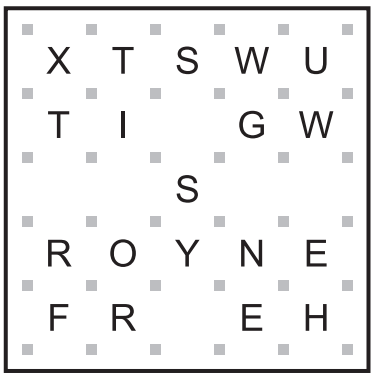

4

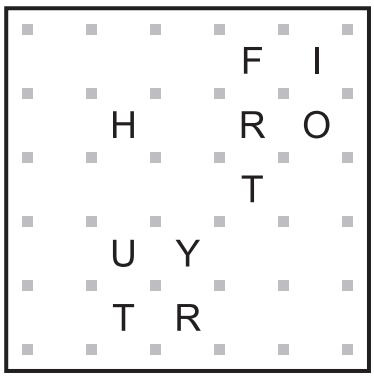

Cihan Altay
www.puzzleratings.org